Name _____

CALCULUS BC
SECTION I, Part B
Time—50 minutes
Number of questions—17

A GRAPHING CALCULATOR IS REQUIRED FOR SOME QUESTIONS ON THIS PART OF THE EXAM.

Directions: Solve each of the following problems, using the available space for scratch work. After examining the form of the choices, decide which is the best of the choices given and fill in the corresponding circle on the answer sheet. No credit will be given for anything written in the exam book. Do not spend too much time on any one problem.

In this exam:

(1) The exact numerical value of the correct answer does not always appear among the choices given. When this happens, select from among the choices the number that best approximates the exact numerical value.

(2) Unless otherwise specified, the domain of a function f is assumed to be the set of all real numbers x for which $f(x)$ is a real number.

(3) The inverse of a trigonometric function f may be indicated using the inverse function notation f^{-1} or with the prefix "arc" (e.g., $\sin^{-1} x = \arcsin x$).

Unauthorized copying or reuse of any part of this page is illegal.

GO ON TO THE NEXT PAGE.

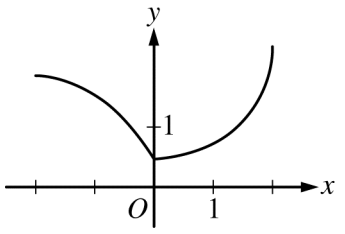

Graph of f

76. The function f, whose graph is shown above, is defined on the interval $-2 \le x \le 2$. Which of the following statements about f is false?

(A) f is continuous at $x = 0$.

(B) f is differentiable at $x = 0$.

(C) f has a critical point at $x = 0$.

(D) f has an absolute minimum at $x = 0$.

(E) The concavity of the graph of f changes at $x = 0$.

---

77. Let f and g be the functions given by $f(x) = e^x$ and $g(x) = x^4$. On what intervals is the rate of change of $f(x)$ greater than the rate of change of $g(x)$?

(A) $(0.831, 7.384)$ only

(B) $(-\infty, 0.831)$ and $(7.384, \infty)$

(C) $(-\infty, -0.816)$ and $(1.430, 8.613)$

(D) $(-0.816, 1.430)$ and $(8.613, \infty)$

(E) $(-\infty, \infty)$

Unauthorized copying or reuse of any part of this page is illegal.

GO ON TO THE NEXT PAGE.

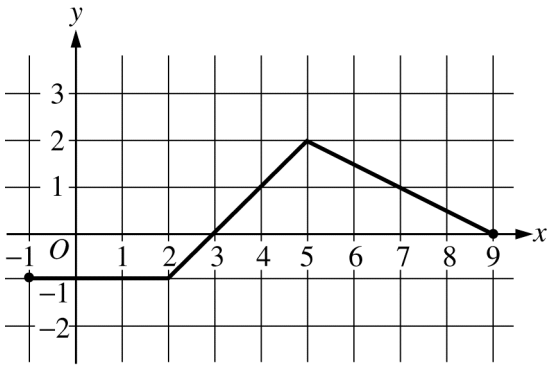

Graph of f

78. The graph of the piecewise linear function f is shown above. What is the value of $\int_{-1}^{9} (3f(x) + 2)\, dx$?

(A) 7.5 (B) 9.5 (C) 27.5 (D) 47 (E) 48.5

---

79. Let f be a function having derivatives of all orders for $x > 0$ such that $f(3) = 2$, $f'(3) = -1$, $f''(3) = 6$, and $f'''(3) = 12$. Which of the following is the third-degree Taylor polynomial for f about $x = 3$?

(A) $2 - x + 6x^2 + 12x^3$

(B) $2 - x + 3x^2 + 2x^3$

(C) $2 - (x - 3) + 6(x - 3)^2 + 12(x - 3)^3$

(D) $2 - (x - 3) + 3(x - 3)^2 + 4(x - 3)^3$

(E) $2 - (x - 3) + 3(x - 3)^2 + 2(x - 3)^3$

Unauthorized copying or reuse of any part of this page is illegal.

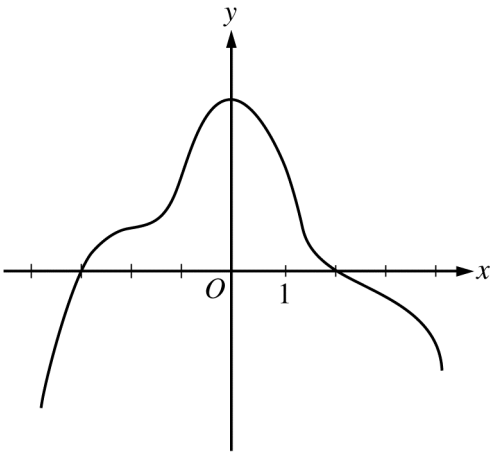

Graph of f'

80. The graph of f', the derivative of the function f, is shown above. Which of the following statements must be true?

I. f has a relative minimum at $x = -3$.

II. The graph of f has a point of inflection at $x = -2$.

III. The graph of f is concave down for $0 < x < 4$.

(A) I only (B) II only (C) III only (D) I and II only (E) I and III only

Unauthorized copying or reuse of any part of this page is illegal.

	$0 < x < 1$	$1 < x < 2$
$f(x)$	Positive	Negative
$f'(x)$	Negative	Negative
$f''(x)$	Negative	Positive

81. Let f be a function that is twice differentiable on $-2 < x < 2$ and satisfies the conditions in the table above. If $f(x) = f(-x)$, what are the x-coordinates of the points of inflection of the graph of f on $-2 < x < 2$?

(A) $x = 0$ only

(B) $x = 1$ only

(C) $x = 0$ and $x = 1$

(D) $x = -1$ and $x = 1$

(E) There are no points of inflection on $-2 < x < 2$.

---

82. What is the average value of $y = \sqrt{\cos x}$ on the interval $0 \le x \le \frac{\pi}{2}$?

(A) -0.637 (B) 0.500 (C) 0.763 (D) 1.198 (E) 1.882

Unauthorized copying or reuse of any part of this page is illegal.

GO ON TO THE NEXT PAGE.

83. If the function f is continuous at $x = 3$, which of the following must be true?

(A) $f(3) < \lim_{x \to 3} f(x)$

(B) $\lim_{x \to 3^-} f(x) \neq \lim_{x \to 3^+} f(x)$

(C) $f(3) = \lim_{x \to 3^-} f(x) = \lim_{x \to 3^+} f(x)$

(D) The derivative of f at $x = 3$ exists.

(E) The derivative of f is positive for $x < 3$ and negative for $x > 3$.

---

84. For $-1.5 < x < 1.5$, let f be a function with first derivative given by $f'(x) = e^{\left(x^4 - 2x^2 + 1\right)} - 2$. Which of the following are all intervals on which the graph of f is concave down?

(A) $(-0.418, 0.418)$ only

(B) $(-1, 1)$

(C) $(-1.354, -0.409)$ and $(0.409, 1.354)$

(D) $(-1.5, -1)$ and $(0, 1)$

(E) $(-1.5, -1.354)$, $(-0.409, 0)$, and $(1.354, 1.5)$

Unauthorized copying or reuse of any part of this page is illegal.

GO ON TO THE NEXT PAGE.

85. The fuel consumption of a car, in miles per gallon (mpg), is modeled by $F(s) = 6e^{\left(\frac{s}{20} - \frac{s^2}{2400}\right)}$, where s is the speed of the car, in miles per hour. If the car is traveling at 50 miles per hour and its speed is changing at the rate of 20 miles/hour^2, what is the rate at which its fuel consumption is changing?

(A) 0.215 mpg per hour

(B) 4.299 mpg per hour

(C) 19.793 mpg per hour

(D) 25.793 mpg per hour

(E) 515.855 mpg per hour

Unauthorized copying or reuse of any part of this page is illegal.

GO ON TO THE NEXT PAGE.

86. If $f'(x) > 0$ for all real numbers x and $\int_4^7 f(t)\,dt = 0$, which of the following could be a table of values for the function f ?

(A)

x	$f(x)$
4	-4
5	-3
7	0

(B)

x	$f(x)$
4	-4
5	-2
7	5

(C)

x	$f(x)$
4	-4
5	6
7	3

(D)

x	$f(x)$
4	0
5	0
7	0

(E)

x	$f(x)$
4	0
5	4
7	6

Unauthorized copying or reuse of any part of this page is illegal.

GO ON TO THE NEXT PAGE.

87. Let R be the region in the first quadrant bounded above by the graph of $y = \ln(3 - x)$, for $0 \le x \le 2$. R is the base of a solid for which each cross section perpendicular to the x-axis is a square. What is the volume of the solid?

(A) 0.442 (B) 1.029 (C) 1.296 (D) 3.233 (E) 4.071

Unauthorized copying or reuse of any part of this page is illegal.

GO ON TO THE NEXT PAGE.

88. The derivative of a function f is increasing for $x < 0$ and decreasing for $x > 0$. Which of the following could be the graph of f?

(A)

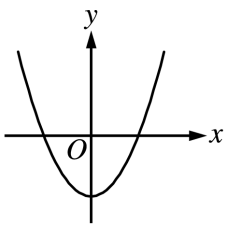

(B)

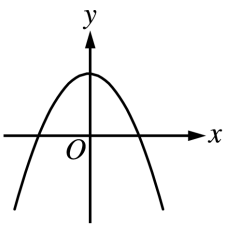

(C)

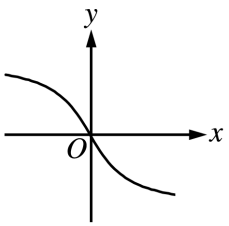

(D)

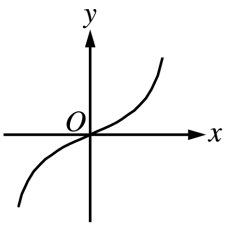

(E)

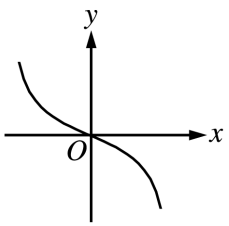

Unauthorized copying or reuse of any part of this page is illegal.

89. A particle moves along a line so that its acceleration for $t \geq 0$ is given by $a(t) = \dfrac{t+3}{\sqrt{t^3+1}}$. If the particle's velocity at $t = 0$ is 5, what is the velocity of the particle at $t = 3$?

(A) 0.713 (B) 1.134 (C) 6.134 (D) 6.710 (E) 11.710

---

90. If the series $\sum_{n=1}^{\infty} a_n$ converges and $a_n > 0$ for all n, which of the following must be true?

(A) $\lim_{n\to\infty} \left| \dfrac{a_{n+1}}{a_n} \right| = 0$

(B) $|a_n| < 1$ for all n

(C) $\sum_{n=1}^{\infty} a_n = 0$

(D) $\sum_{n=1}^{\infty} n a_n$ diverges.

(E) $\sum_{n=1}^{\infty} \dfrac{a_n}{n}$ converges.

Unauthorized copying or reuse of any part of this page is illegal.

GO ON TO THE NEXT PAGE.

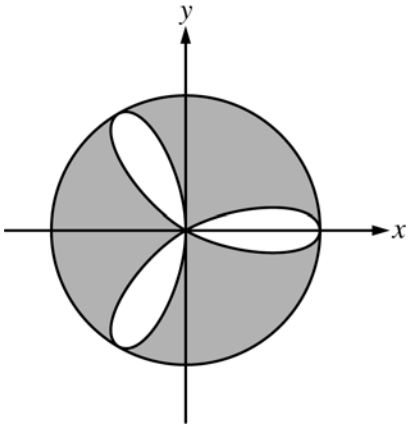

91. The figure above shows the graphs of the polar curves $r = 2\cos(3\theta)$ and $r = 2$. What is the sum of the areas of the shaded regions?

(A) 0.858 (B) 3.142 (C) 8.566 (D) 9.425 (E) 15.708

Unauthorized copying or reuse of any part of this page is illegal.

GO ON TO THE NEXT PAGE.

92. The function h is differentiable, and for all values of x, $h(x) = h(2 - x)$. Which of the following statements must be true?

I. $\int_0^2 h(x)\,dx > 0$

II. $h'(1) = 0$

III. $h'(0) = h'(2) = 1$

(A) I only

(B) II only

(C) III only

(D) II and III only

(E) I, II, and III

END OF SECTION I

IF YOU FINISH BEFORE TIME IS CALLED, YOU MAY CHECK YOUR WORK ON PART B ONLY.

DO NOT GO ON TO SECTION II UNTIL YOU ARE TOLD TO DO SO.

MAKE SURE YOU HAVE DONE THE FOLLOWING.

- **PLACED YOUR AP NUMBER LABEL ON YOUR ANSWER SHEET**
- **WRITTEN AND GRIDDED YOUR AP NUMBER CORRECTLY ON YOUR ANSWER SHEET**
- **TAKEN THE AP EXAM LABEL FROM THE FRONT OF THIS BOOKLET AND PLACED IT ON YOUR ANSWER SHEET**

AFTER TIME HAS BEEN CALLED, TURN TO PAGE 38 AND ANSWER QUESTIONS 93–96.

Unauthorized copying or reuse of any part of this page is illegal.